Me and My Shadow

by ReadWorks

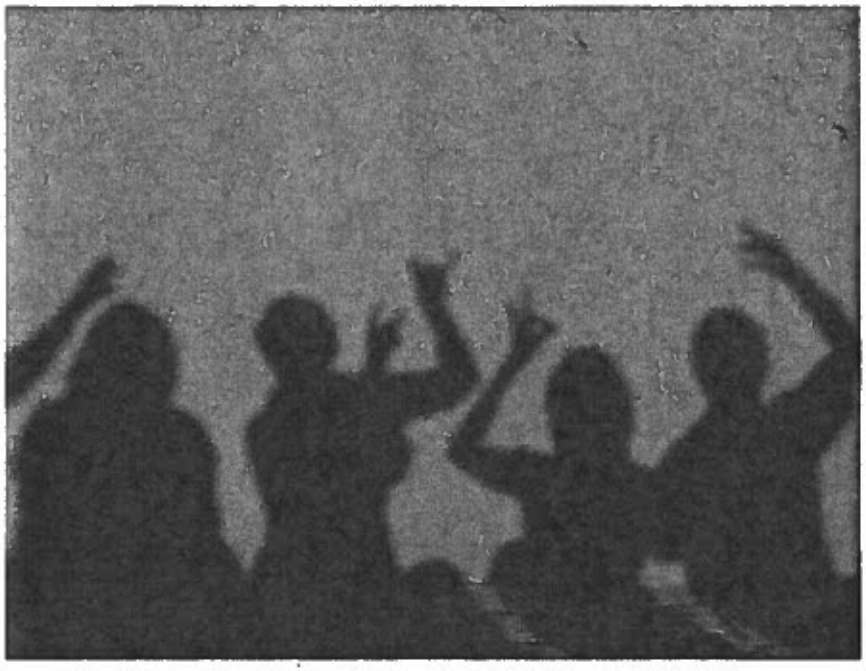

It was a bright, sunny day. Stella and her mom took a walk.

"Look, Mom," said Stella. She pointed to the ground.

"I can see my shadow!"

"Right," said her mom.

"Your body blocks the sun. The place where the light is blocked is your shadow. Watch this," Stella's mom said.

She moved her fingers. Their shadow looked like a flying bird. She put out her arm. The shadow looked like a wiggly snake. Stella laughed.

"This is fun in the sun!" she said.

ReadWorks.org · © 2013 ReadWorks®, Inc. All rights reserved.

Name: _____ Date: Wednesday-Week 2

1. Who is this story about?

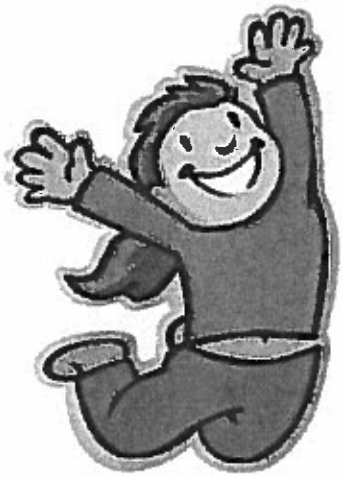

Stella only

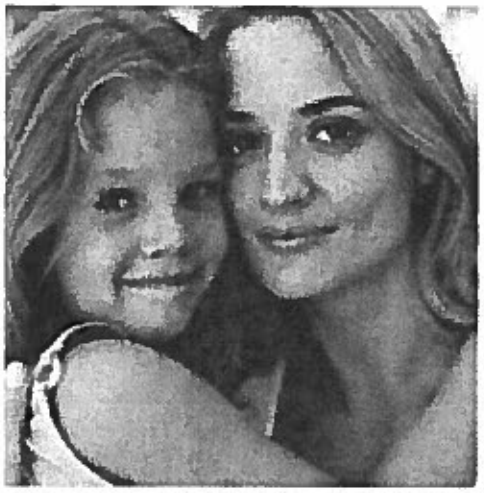

Stella and her mom

2. What was the weather like for Stella's walk?

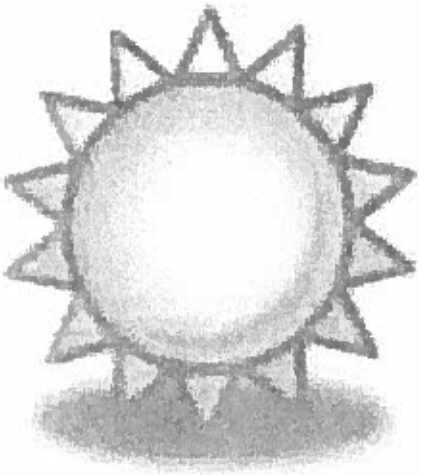

sunny

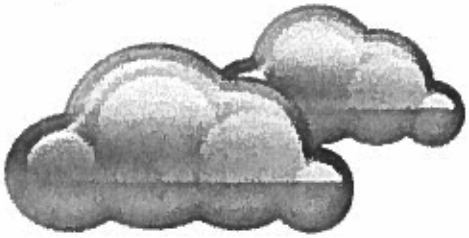

cloudy

ReadWorks.org · © 2020 ReadWorks®, Inc. All rights reserved.

3. What does Stella see on the ground?

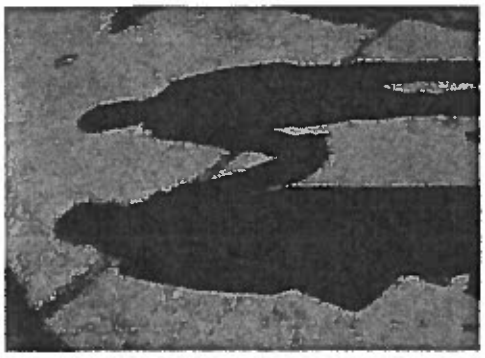

her shadow

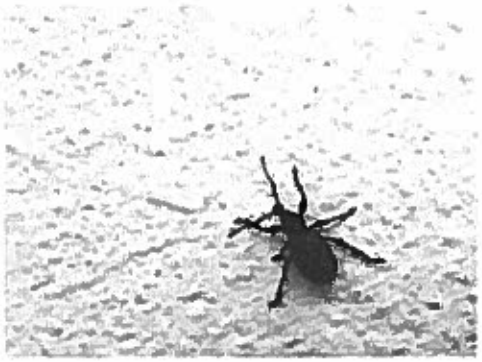

a bug

4. What do we call the place where light is blocked by your body?

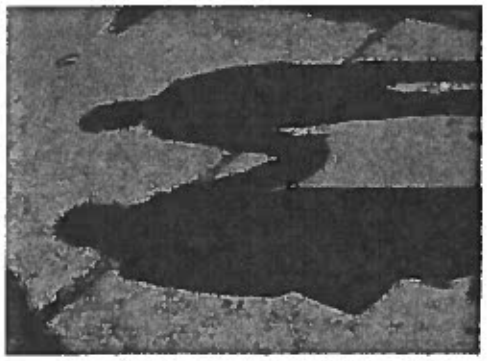

your shadow

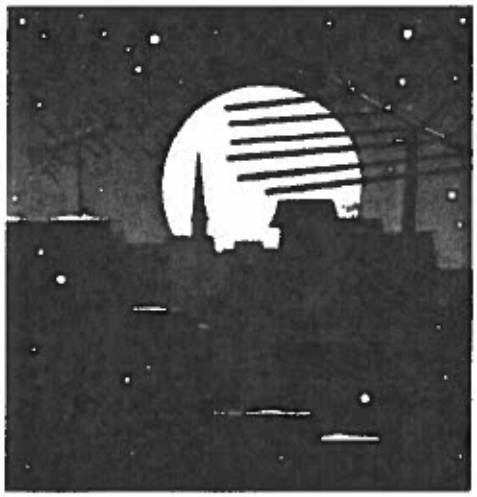

the dark

ReadWorks.org · © 2020 ReadWorks®, Inc. All rights reserved.

5. When Stella's mom moved her fingers, what did their shadow look like?

6. What did you learn from "Me and My Shadow"?

7. Draw a picture of Stella and her mom on their walk.

ReadWorks.org · © 2020 ReadWorks®, Inc. All rights reserved.

Name Wednesday-Week 2

Lesson 1 Reteach

Tally Charts

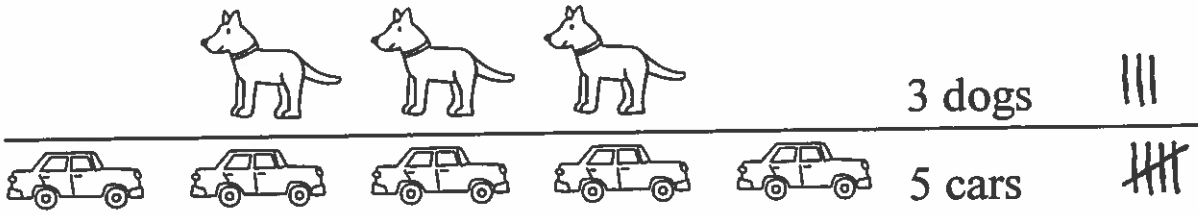

Tally marks tell how many.

Circle the tally marks that tell how many.

1. 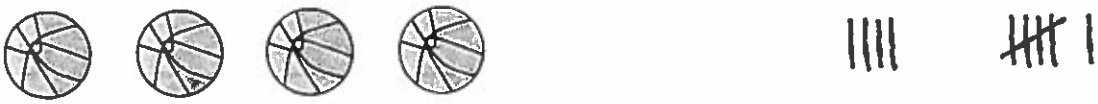

2. 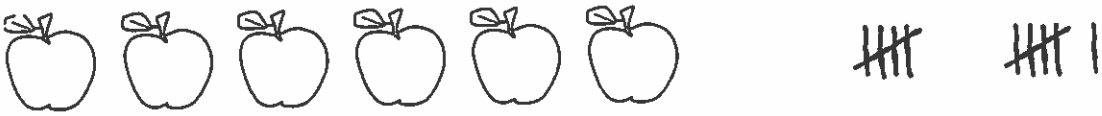

Circle the objects that match the tally marks.

3. 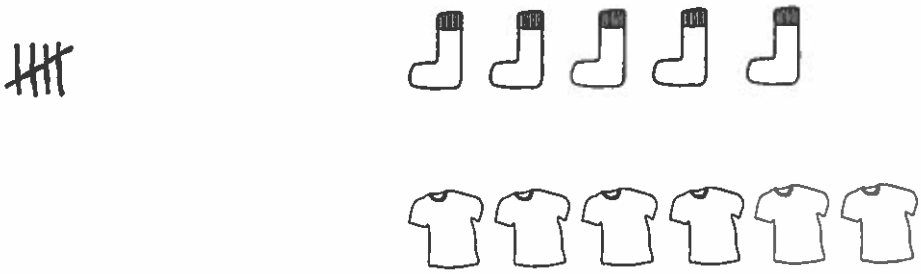

4. 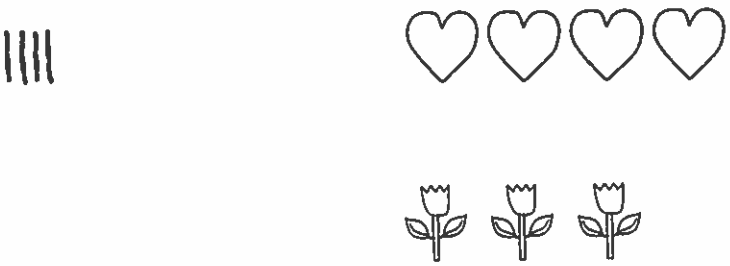

Name:_____ Wednesday-Week 2

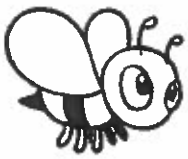

Garden Flowers

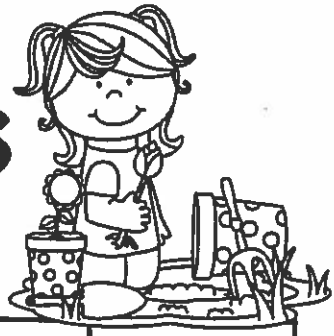

Directions: Write each total to complete the tally chart below. Then answer the questions.

Flowers in the Garden		Total
Daisies	𝍸 𝍸 𝍸 𝍸	
Tulips	𝍸 𝍸 𝍸	

1. How many 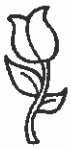 are in the garden? _____

2. How many 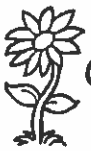 are in the garden? _____

3. How many 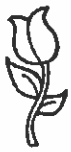 and 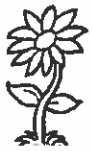 are there altogether?

_____

4. How many more 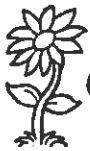 are there than 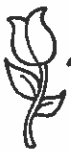 ?

_____

5. There are fewer 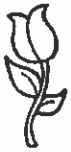 than 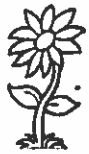 . Circle your answer.

TRUE FALSE

© 2015 Created by Mike & Kathy Estela www.chilimath.com

Name: _____ Date: Wednesday - Week 2

Today is: Monday | Tuesday | Wednesday | Thursday | Friday

If you could go to any place, where would you go?

carnival

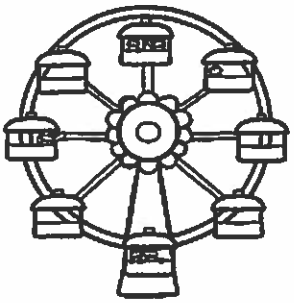

castle

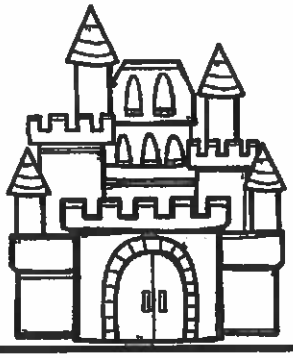

circus

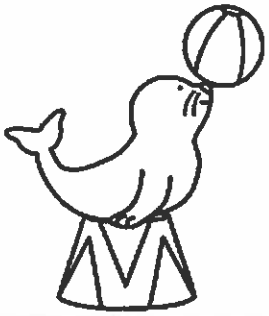

North Pole

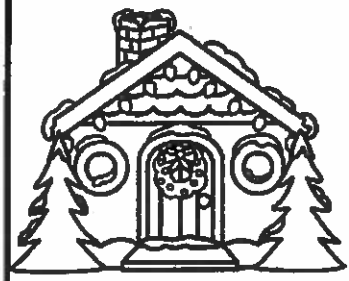

Draw a Picture

©Teaching BillFizzCend 2016

☆ I used capital letters. ☆ I used spaces. ☆ I used punctuation.